sns academy
a fingerprint school
Sincerity, Nobility and Service

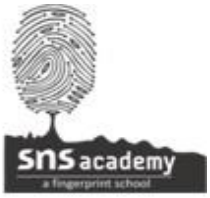

PERIODIC TEST- 1(2022-2023)

NAME:_____

SUBJECT: SCIENCE
GRADE: 3 _____
DATE: 14. 7. 22
Time: $1^{1/2}$ Hour

MARKS OBTAINED
TOTAL 20

I. Choose the correct answer. (3 **X 1 = 3)**

1. Becoming bigger in size, is one of the life processes called _____.

   a. Nutrition b. Sensitivity c. Movement d. Growth

2. Plants don't need shelter, but they need_____ to breathe.

   a. Change b. Air c. Stem d. Living

3. An example for non-living moving thing is_____.

   a. Dog b. Cloud c. Snake d. Baby

II. Fill in the blanks **(2 x 1 = 2)**

4. Plants breathe through a small pores called _____.

5. Animals understand their surroundings using their_____organs.

III. Identify the pictures and write a sentence to describe the picture.

(3 x 1 = 3)

6.

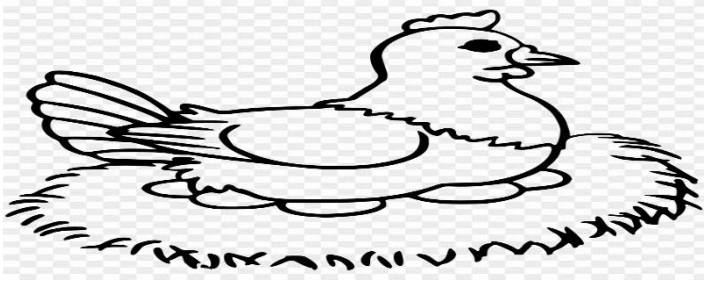

_____

7.

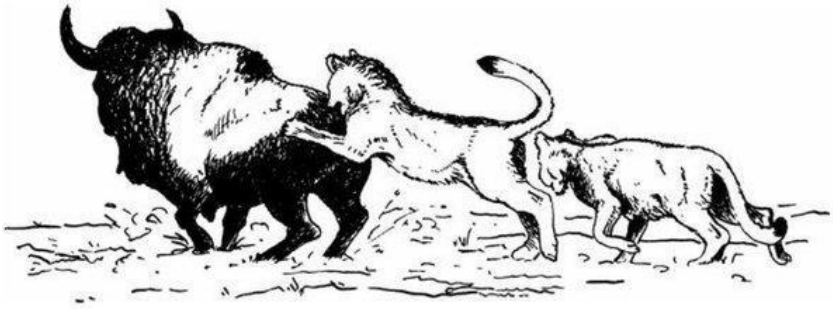

_____

8.

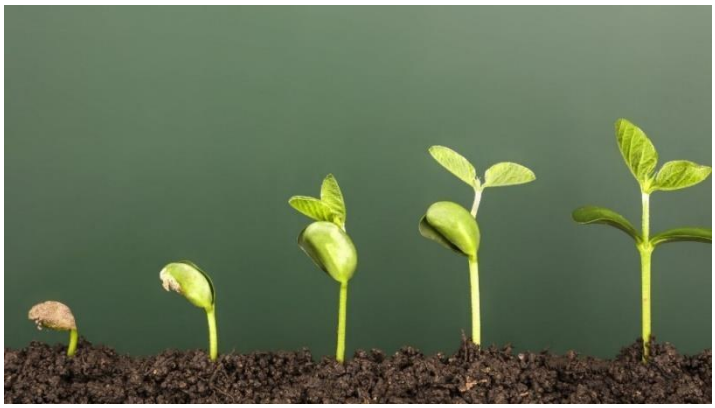

_____

IV.

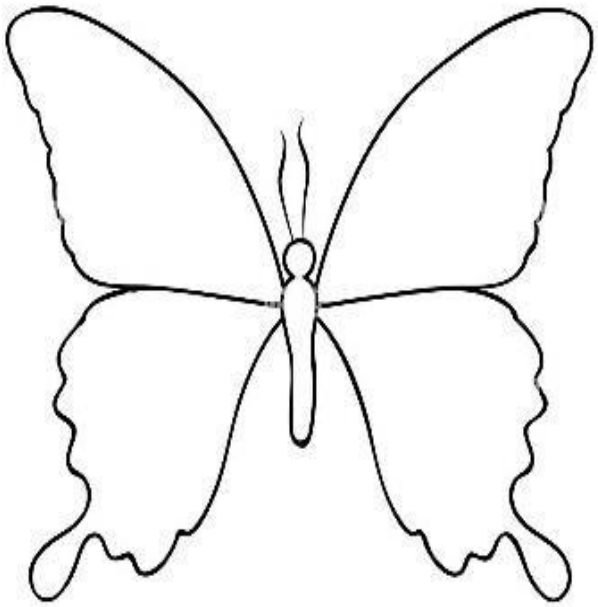

Colour the butterfly and answer the questions. **(4 x ½ = 2)**

a. Does it grow?

_____

b. Does it reproduce?

_____

c. Does it breathe?

_____

d. Does it walk?

_____

V. Answer the questions. **(2x 3 = 6)**

9. When we do heavy exercises, our body releases the excess water and sweat. Explain what type of life process it is?

_____

_____

_____

10. Why do living things need nutrition?

VI. Write briefly **(1 x 3 = 3)**

11. Write about the seven life processes of living things.

VII. Draw any two living things and non-living things. (4 x 1/4 = 1)

LIVING THINGS	NON-LIVING THINGS